Name: _____

Simple Machines

Fill in the chart except for the cells with lines in them.

Illustration	Type of Machine	Mechanical Advantage	Ideal Mechanical Advantage
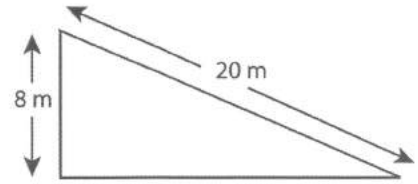		_____	
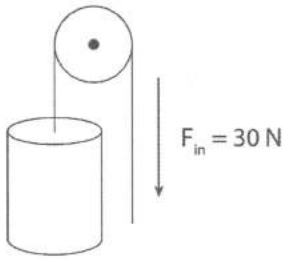			
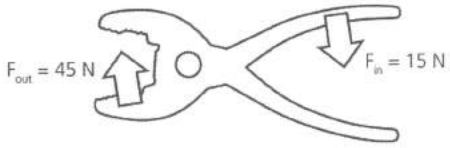			_____
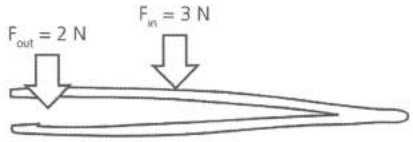			_____
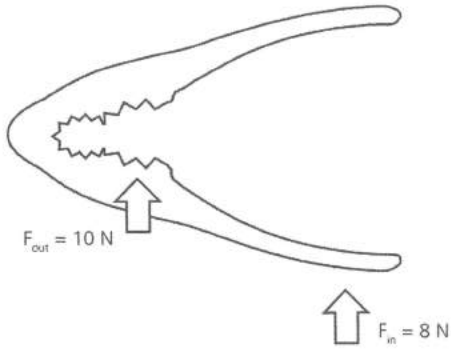			_____

Copyright © 2010 Pearson Canada Inc.
The right to reproduce this page is restricted to the purchasing school.